Student Name: _____ **Score:**

Parallel Lines Worksheet

State whether the given pair of lines are parallel:

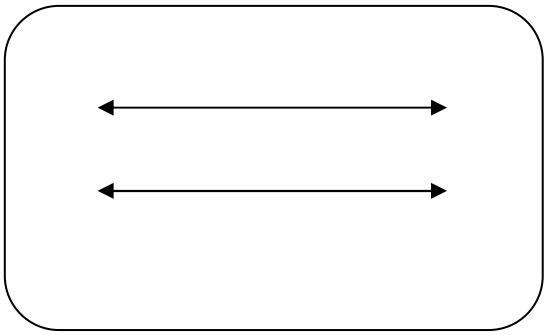

Answer: _____

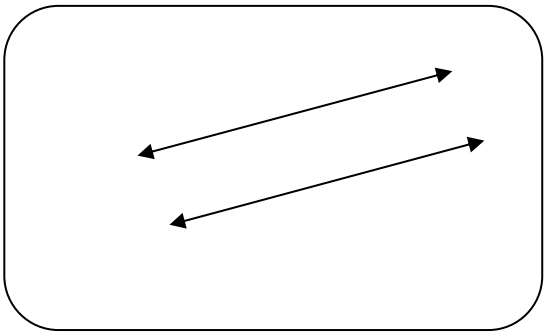

Answer: _____

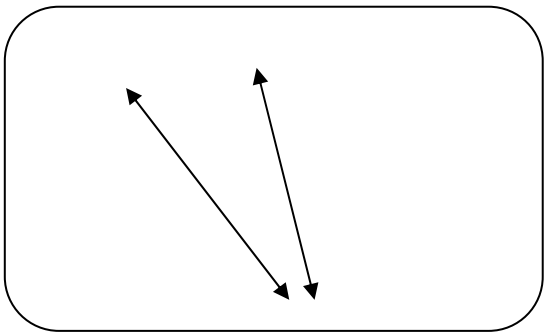

Answer: _____

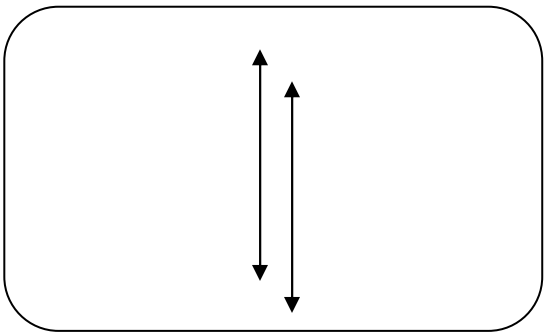

Answer: _____

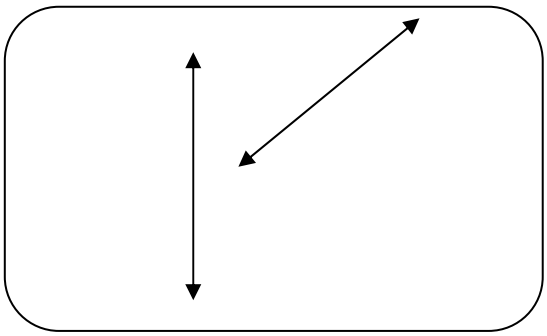

Answer: _____

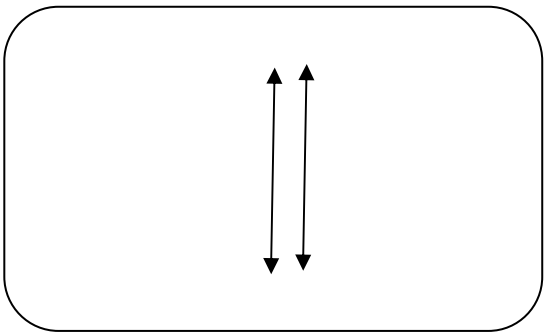

Answer: _____

Student Name: _____ **Score:**

Answers

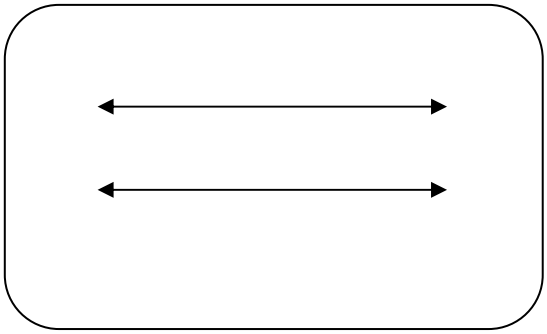

Answer: Parallel lines

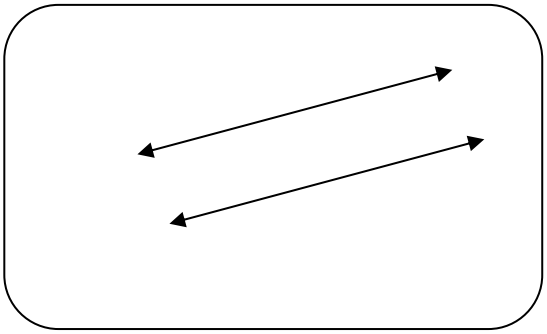

Answer: Parallel lines

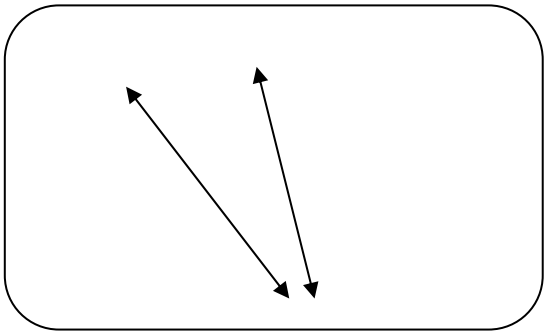

Answer: Non-parallel lines

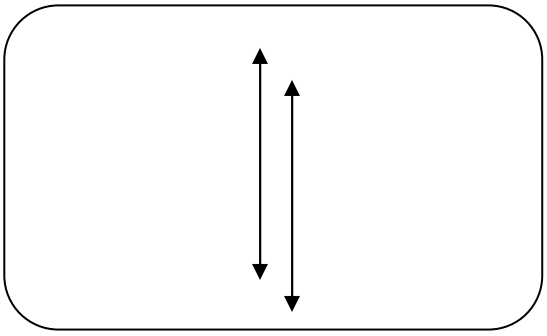

Answer: Parallel lines

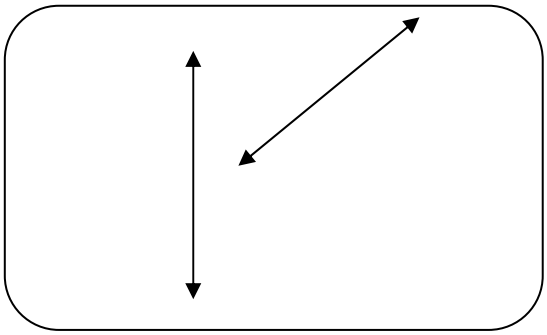

Answer: Non-parallel lines

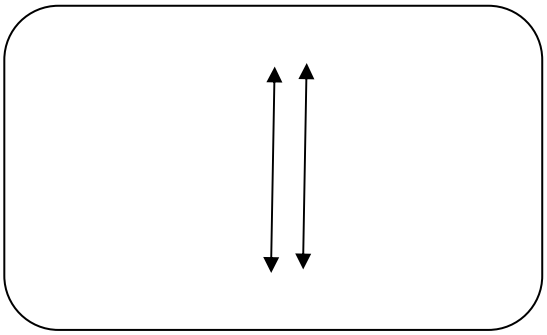

Answer: Parallel lines