Name Date

VOLUME: COUNT THE CUBES 2

Write down the volume of each of these shapes by working out the number of cubes.

1) 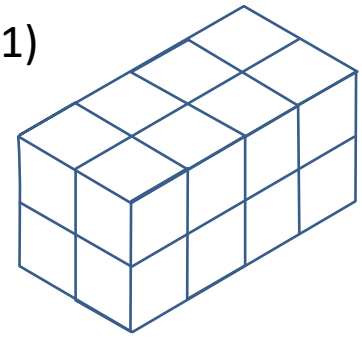	2) 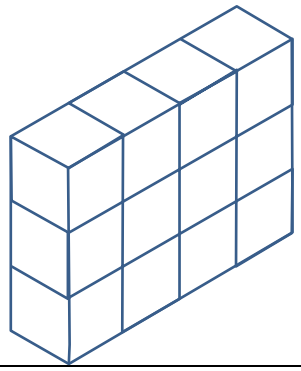	3) 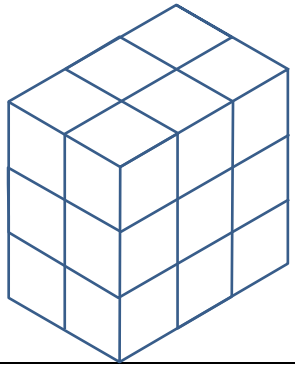
Volume: _____ cubes	Volume: _____ cubes	Volume: _____ cubes

4) 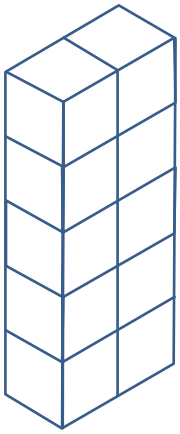	5) 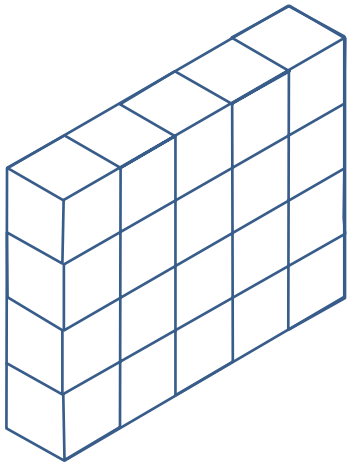	6) 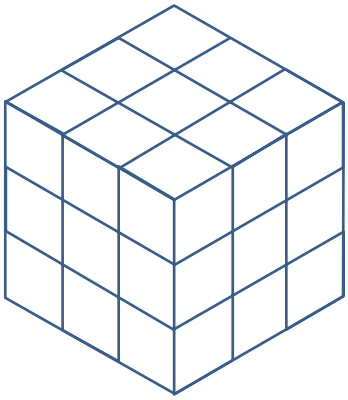
Volume: _____ cubes	Volume: _____ cubes	Volume: _____ cubes

7) 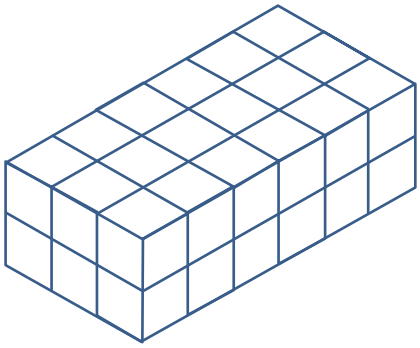	8) 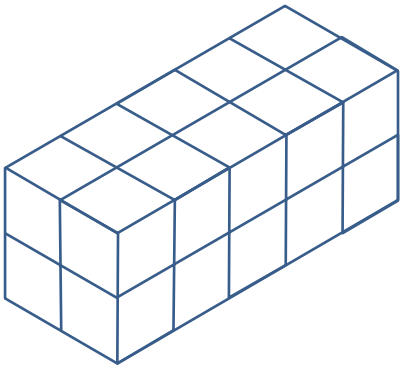
Volume: _____ cubes	Volume: _____ cubes

Free Math sheets, Math games and Math help
MATH-SALAMANDERS.COM

Name Date

VOLUME: COUNT THE CUBES 2 ANSWERS

1) 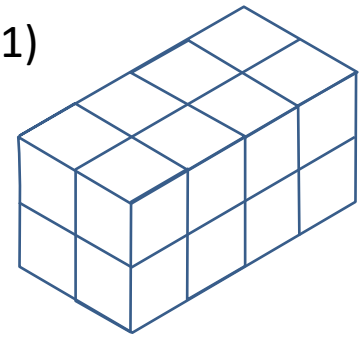	2) 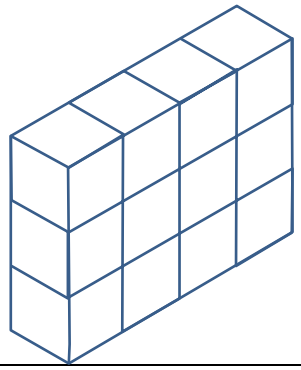	3) 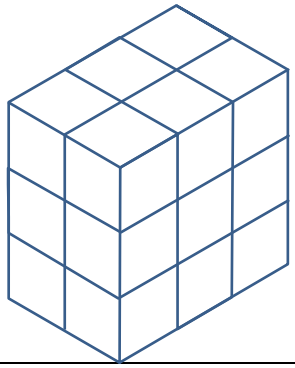
Volume: 16 cubes	Volume: 12 cubes	Volume: 18 cubes

4) 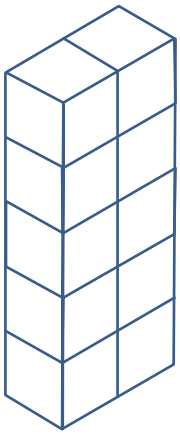	5) 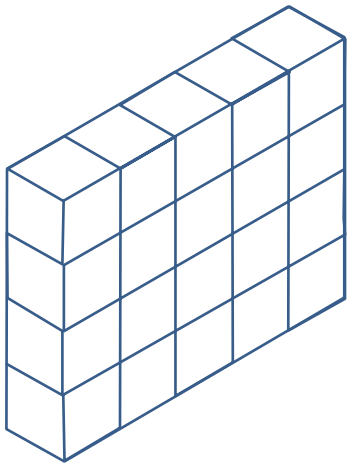	6) 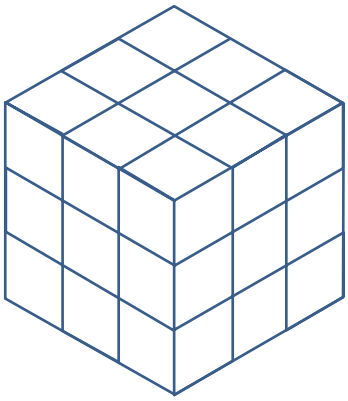
Volume: 10 cubes	Volume: 20 cubes	Volume: 27 cubes

7) 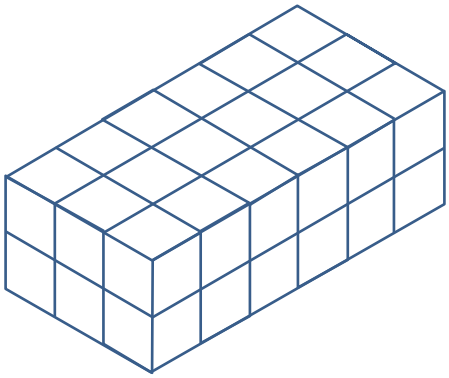	8) 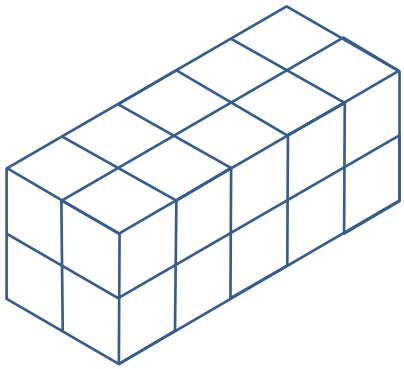
Volume: 36 cubes	Volume: 20 cubes

Free Math sheets, Math games and Math help
MATH-SALAMANDERS.COM