Name Date

VOLUME: COUNT THE CUBES 1

Write down the volume of each of these shapes by working out the number of cubes.

1) 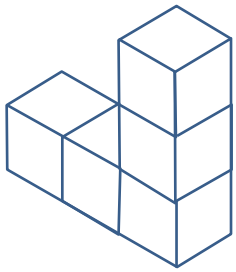	2) 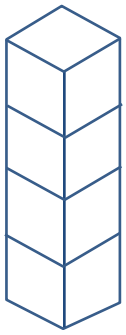	3) 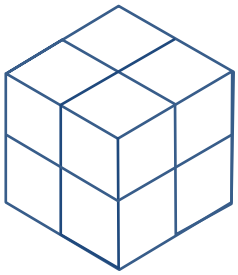
Volume: _____ cubes	Volume: _____ cubes	Volume: _____ cubes

4) 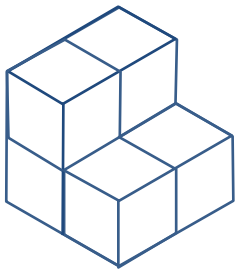	5) 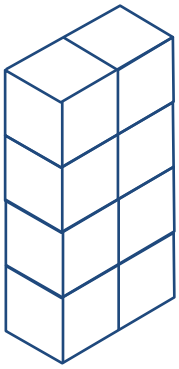	6) 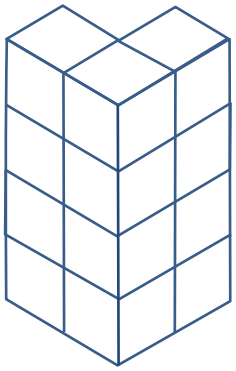
Volume: _____ cubes	Volume: _____ cubes	Volume: _____ cubes

7) 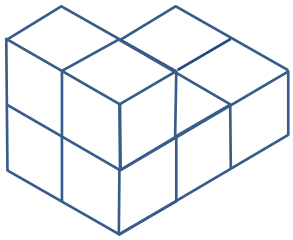	8) 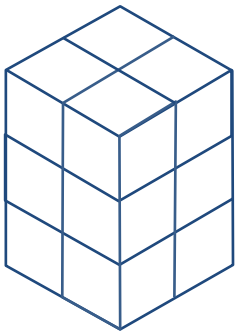	9) 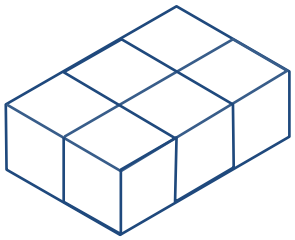
Volume: _____ cubes	Volume: _____ cubes	Volume: _____ cubes

Free Math sheets, Math games and Math help
MATH-SALAMANDERS.COM

Name Date

VOLUME: COUNT THE CUBES 1 ANSWERS

Write down the volume of each of these shapes by working out the number of cubes.

1) 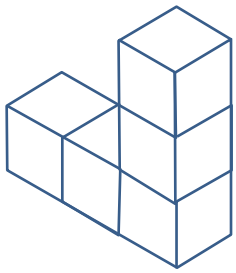	2) 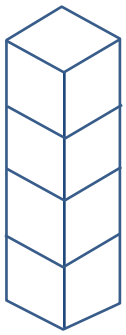	3) 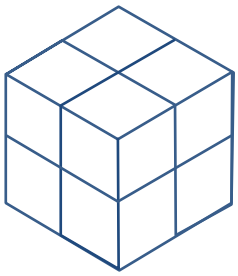
Volume: 5 cubes	Volume: 4 cubes	Volume: 8 cubes

4) 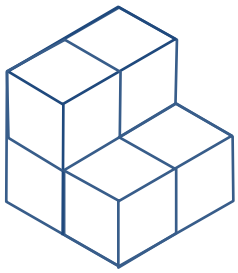	5) 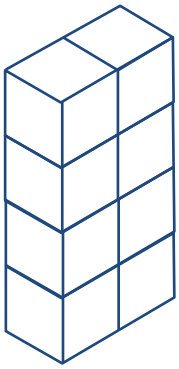	6) 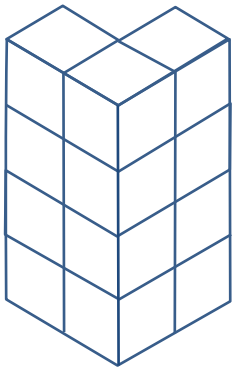
Volume: 6 cubes	Volume: 8 cubes	Volume: 12 cubes

7) 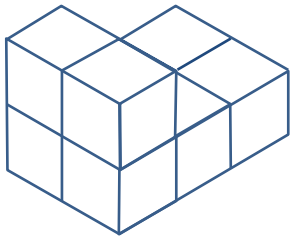	8) 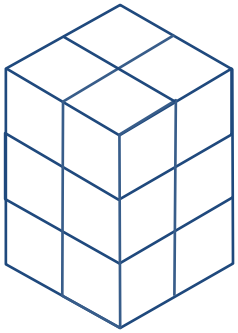	9) 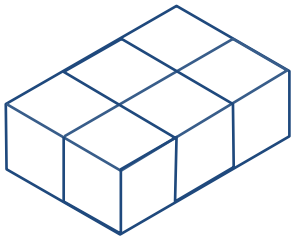
Volume: 8 cubes	Volume: 12 cubes	Volume: 6 cubes

Free Math sheets, Math games and Math help
MATH-SALAMANDERS.COM