Name : _____ Score : _____

Ordering Numbers

A) Order the numbers from least to greatest.

1)

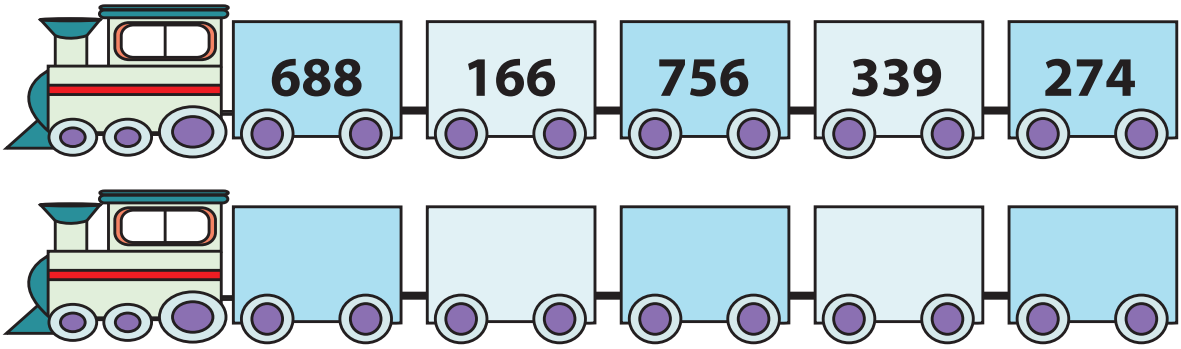

2)

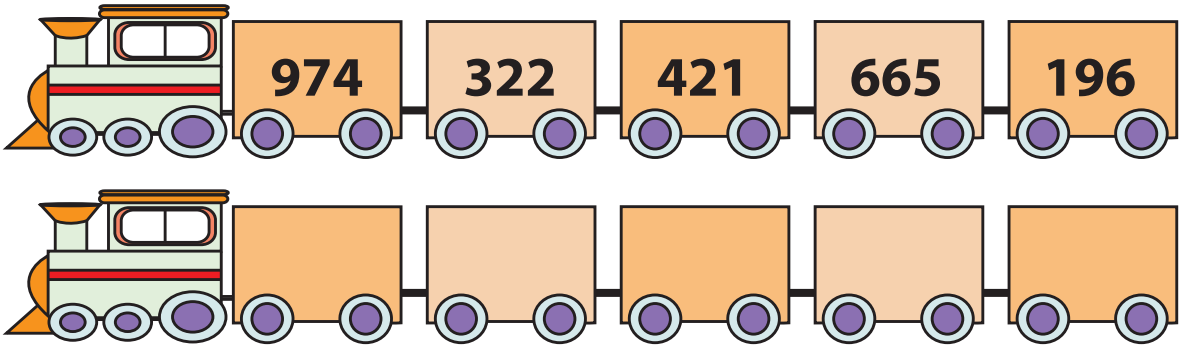

B) Order the numbers from greatest to least.

1)

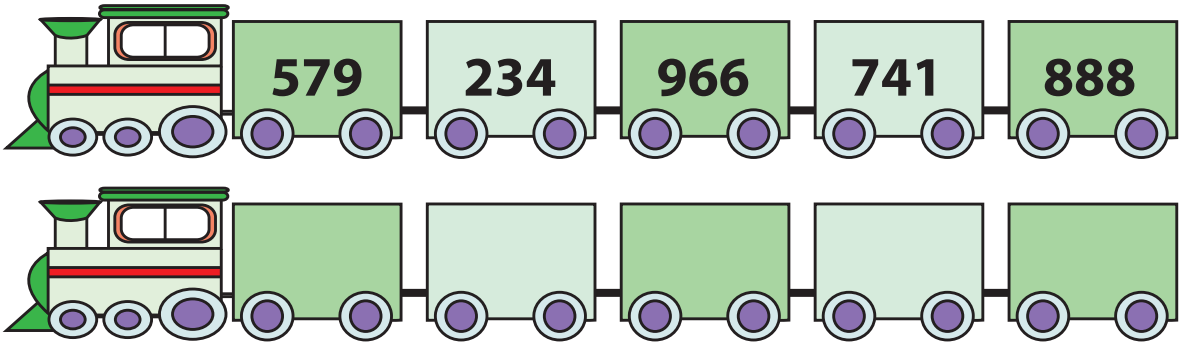

2)

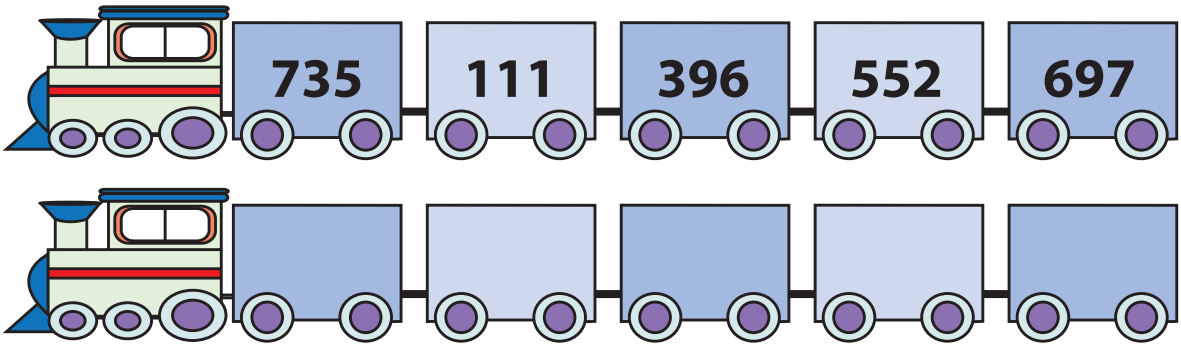

Name : _____ Score : _____

Ordering Numbers

A) Order the numbers from least to greatest.

1)

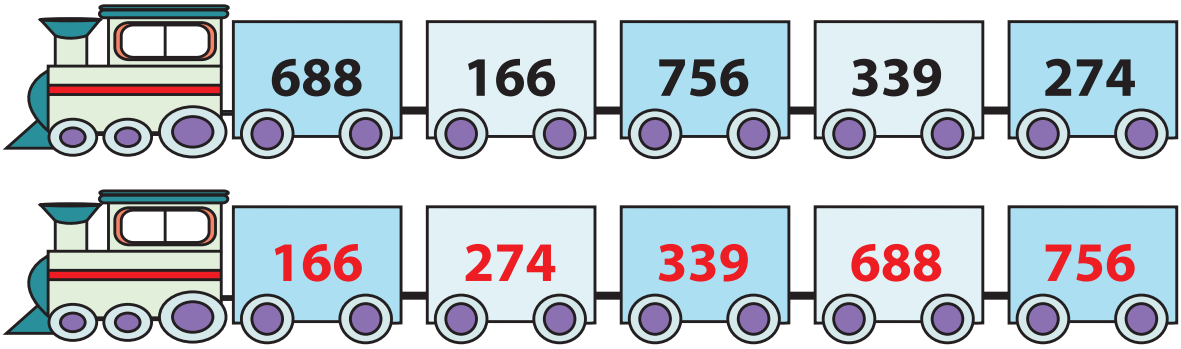

2)

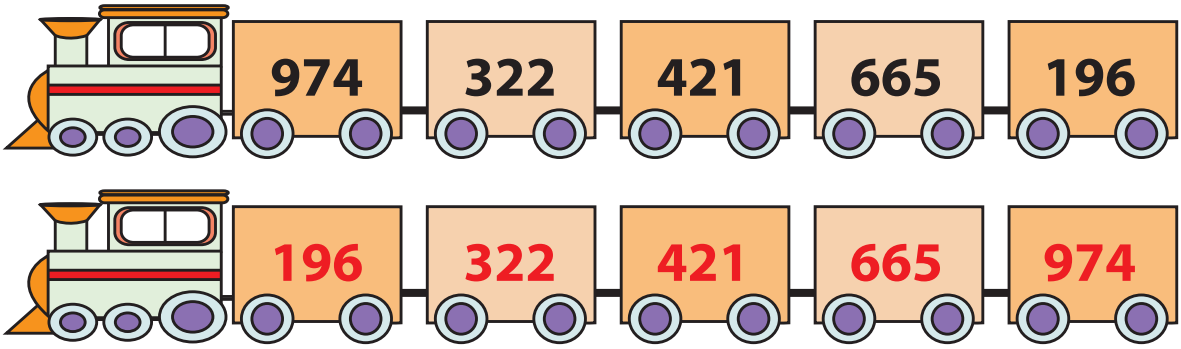

B) Order the numbers from greatest to least.

1)

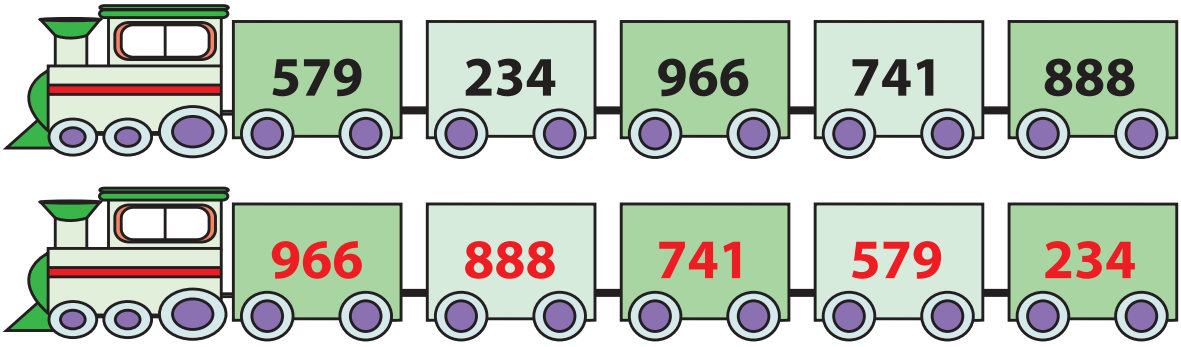

2)

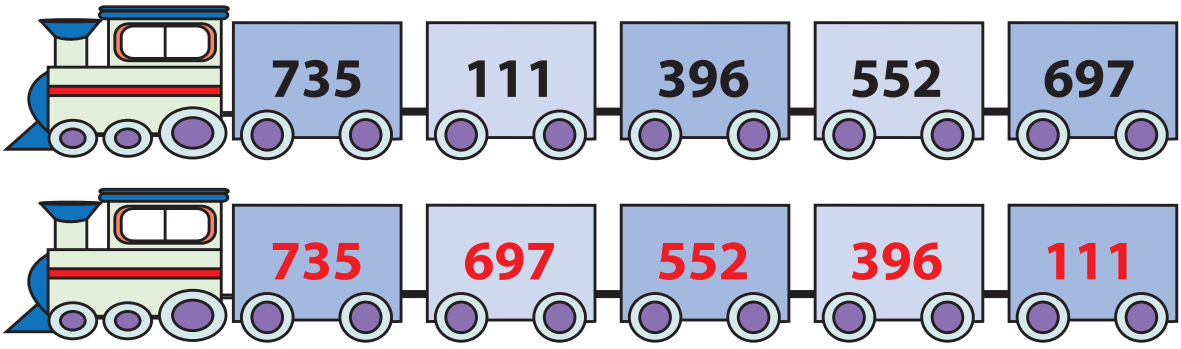