

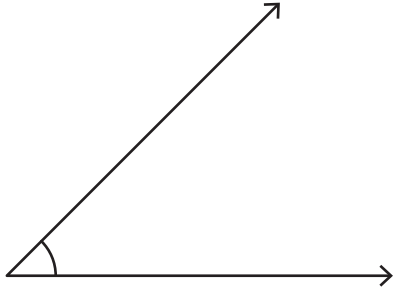
Name : _____

Measuring Angles - 5° Increments

Inner scale: S1

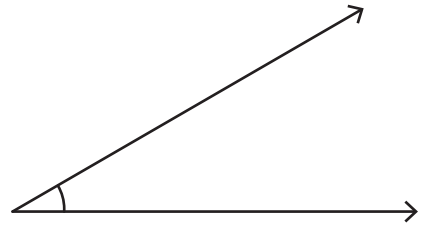
Measure each angle using a protractor.

1)



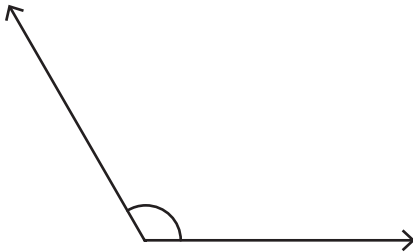
Angle: _____

2)



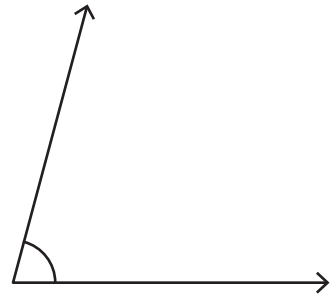
Angle: _____

3)



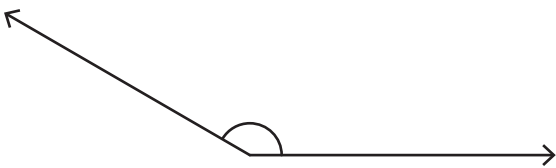
Angle: _____

4)



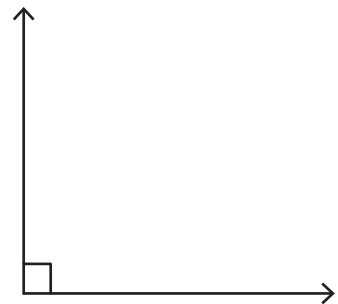
Angle: _____

5)



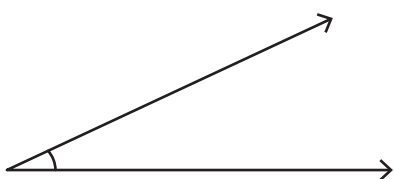
Angle: _____

6)



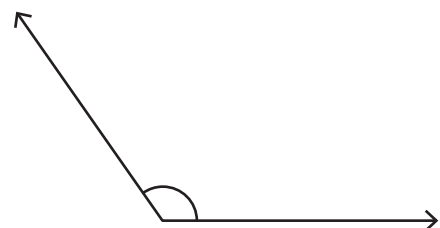
Angle: _____

7)



Angle: _____

8)



Angle: _____

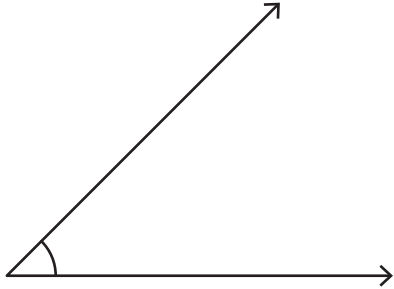
Name : _____

Measuring Angles - 5° Increments

Inner scale: S1

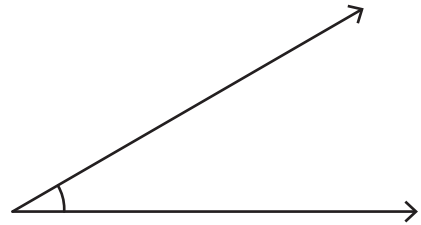
Measure each angle using a protractor.

1)



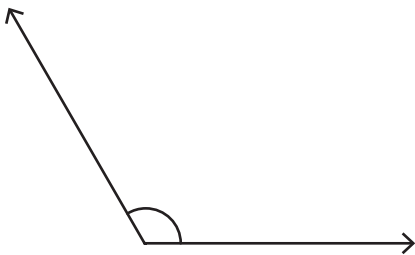
Angle: 45°

2)



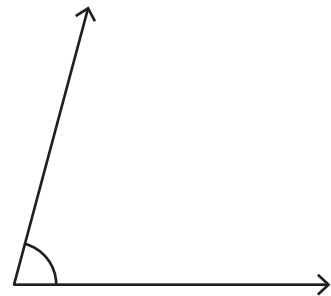
Angle: 30°

3)




Angle: 120°

4)



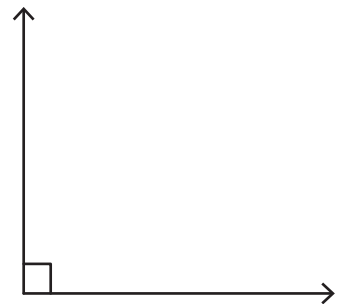
Angle: 75°

5)



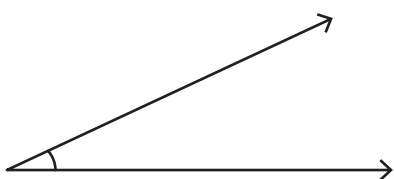
Angle: 150°

6)



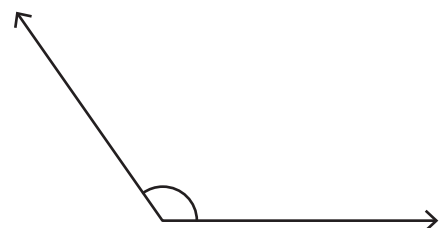
Angle: 90°

7)



Angle: 25°

8)



Angle: 125°