Name:_____

Learning Objective: I can use the minute and hour hand to correctly display a given time.

I am drawing the minute hand in:

And the hour hand in:

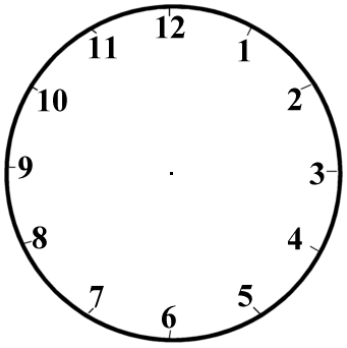

7 o'clock

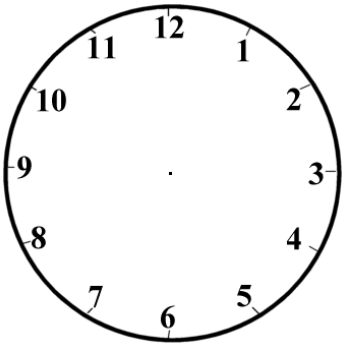

10 o'clock

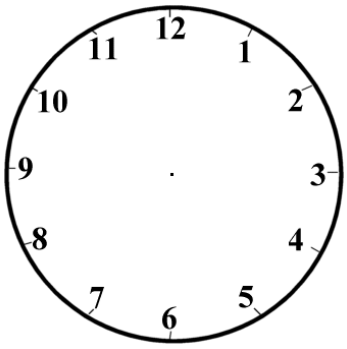

11 o'clock

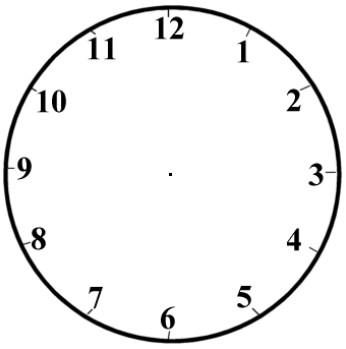

Half past 6

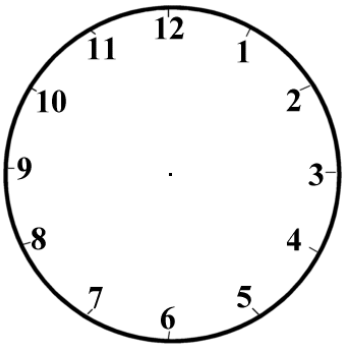

4 o'clock

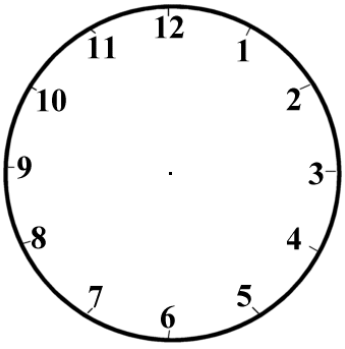

Half Past 4

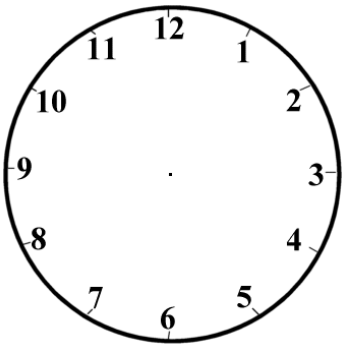

Half past 12

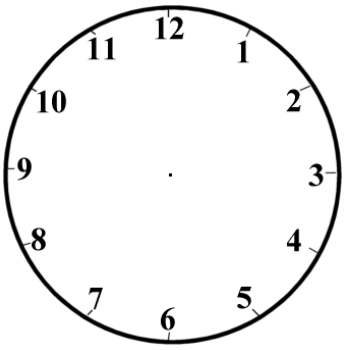

Half Past 2

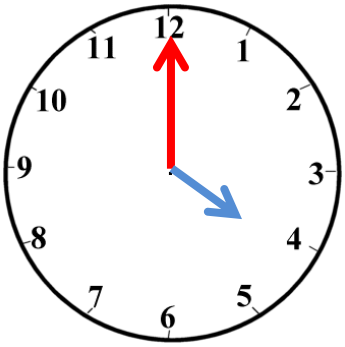
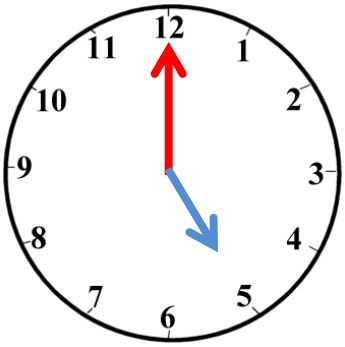
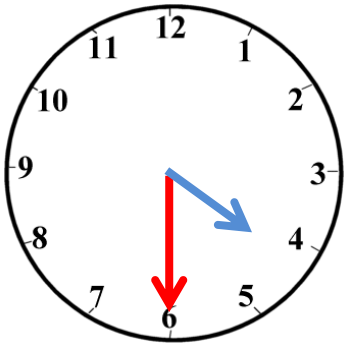
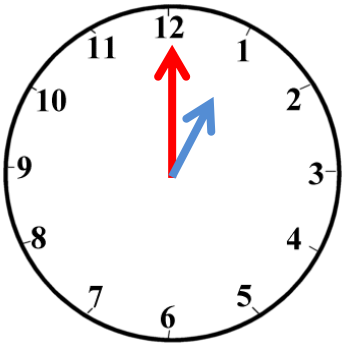
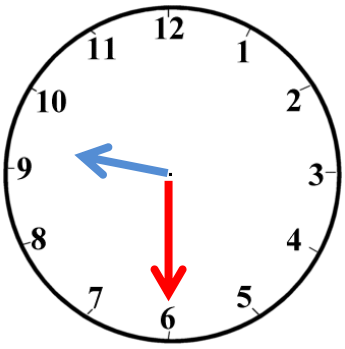
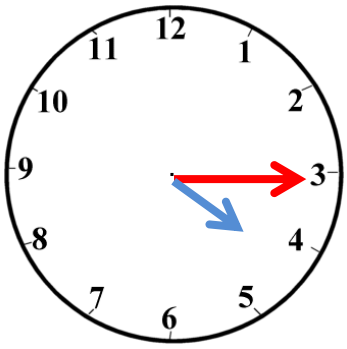
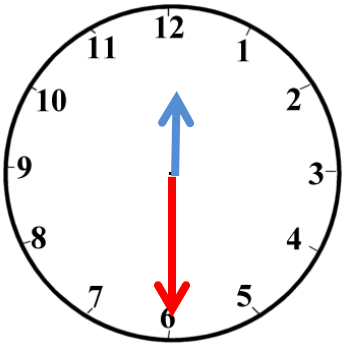
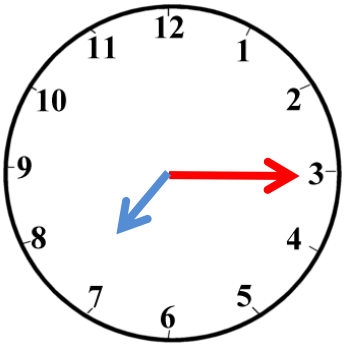
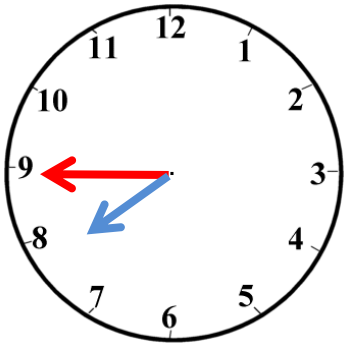
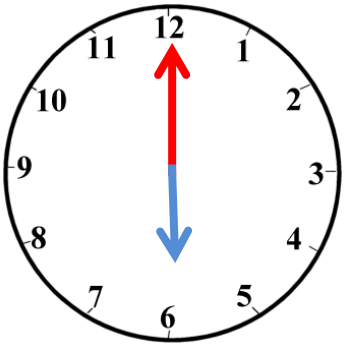
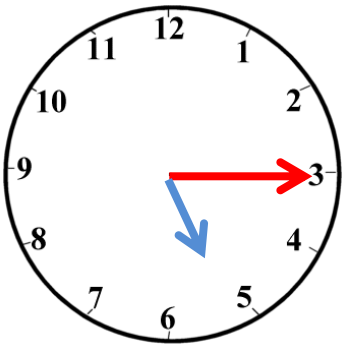
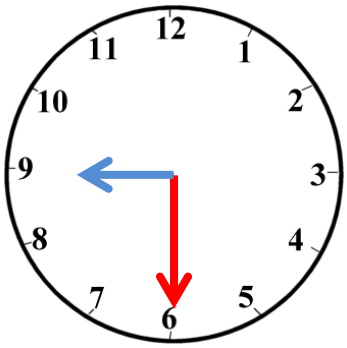