Q1.

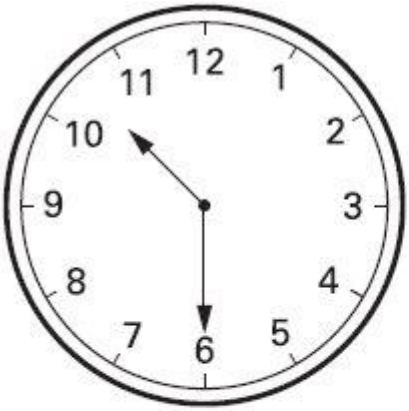

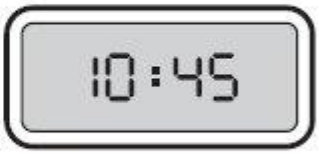

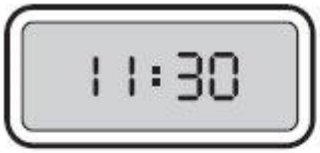

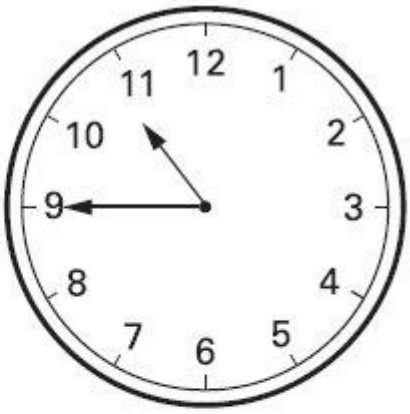

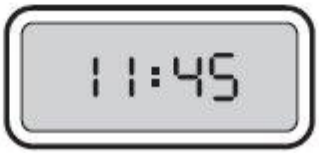

Two clocks show the same time.

Tick (✓) them.

1 mark

Q2.

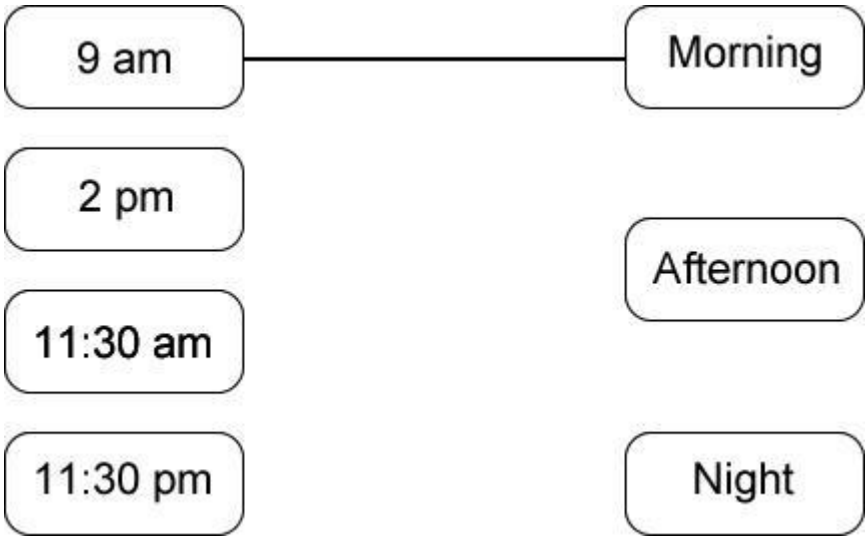

Match all the times to the correct time of day.

One is done for you.

2 marks

Q3.

The time is

8:15

John has to be ready for school in half an hour.

Tick (✓) the time when he has to be ready.

8:20	8:25	8:30	8:45	8:55

1 mark

Q4.

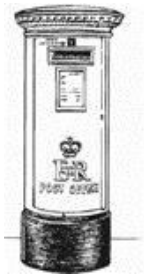

These are the times letters are collected from a post box.

Monday to Friday	Saturday	Sunday
8am 2pm 6:30pm	11:30am	no collection

What day is there no collection?

1 mark

Carla posts a letter at **9am on Monday**.

How **long** will it be before it is collected?

hours

1 mark

Gareth posts a letter on **Saturday at 3pm**.

When is it collected from the post box?

day _____ time _____

1 mark

Q5.

Circle the time that is 30 minutes **before** midnight.

12:30 am 12:30 pm

11:30 am 11:30 pm 3 am

1 mark

Q6.

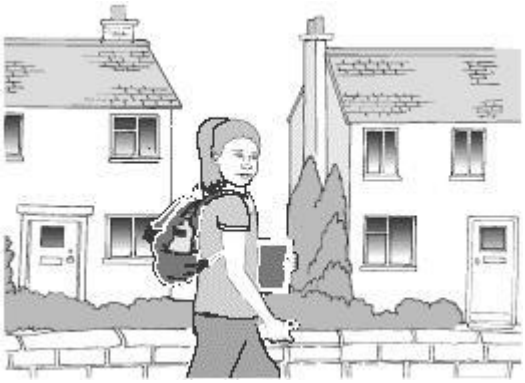

Holly takes **half an hour** to walk from home to school.

She arrives at school at 8:25am.

At what time did she leave home?

am

1 mark

Dev leaves school at half past three.

He arrives home at ten past four.

How many minutes did it take him to get home?

minutes

1 mark