Reading line graphs

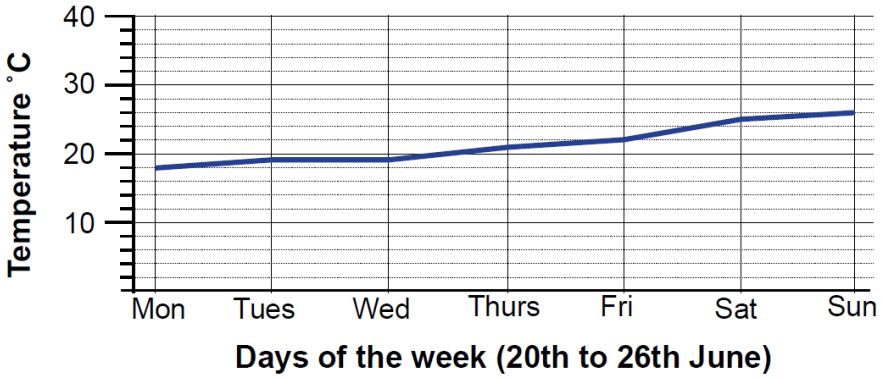

Use the temperature chart to answers questions 1 to 4.

Temperatures (in celsius) from 20th to 26th June

1. Which day was the warmest?
2. Which was the coldest?
3. What was the temperature on Saturday?
4. When was the biggest change in temperature?

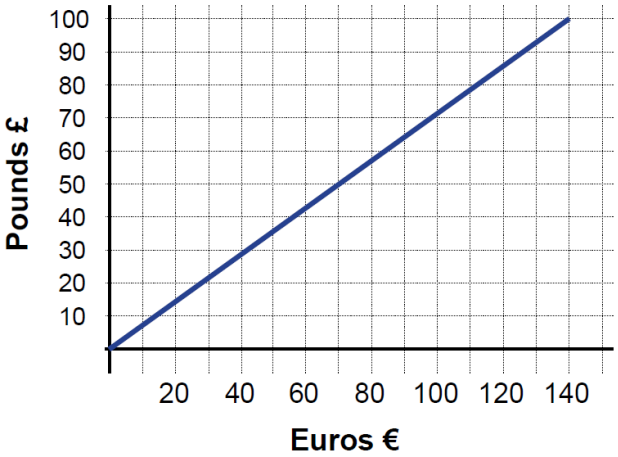

Use this currency conversion chart to answer questions 5 to 8.
The chart shows pounds (£) and euros (€)

Currency conversion chart

5. About how many euros will I get for these amounts: £25, £50, £70, £100?
6. About how many pounds will I get for these amounts: €25, €50, €70, €100?
7. I exchanged £100 into euros. On my holiday I spent €110 altogether. When I got home I exchanged the money left over back into pounds. Using the conversion chart about how much money did I get back?

© BBC 2011